Deux droites sont perpendiculaires si elles se coupent en formant un angle droit.

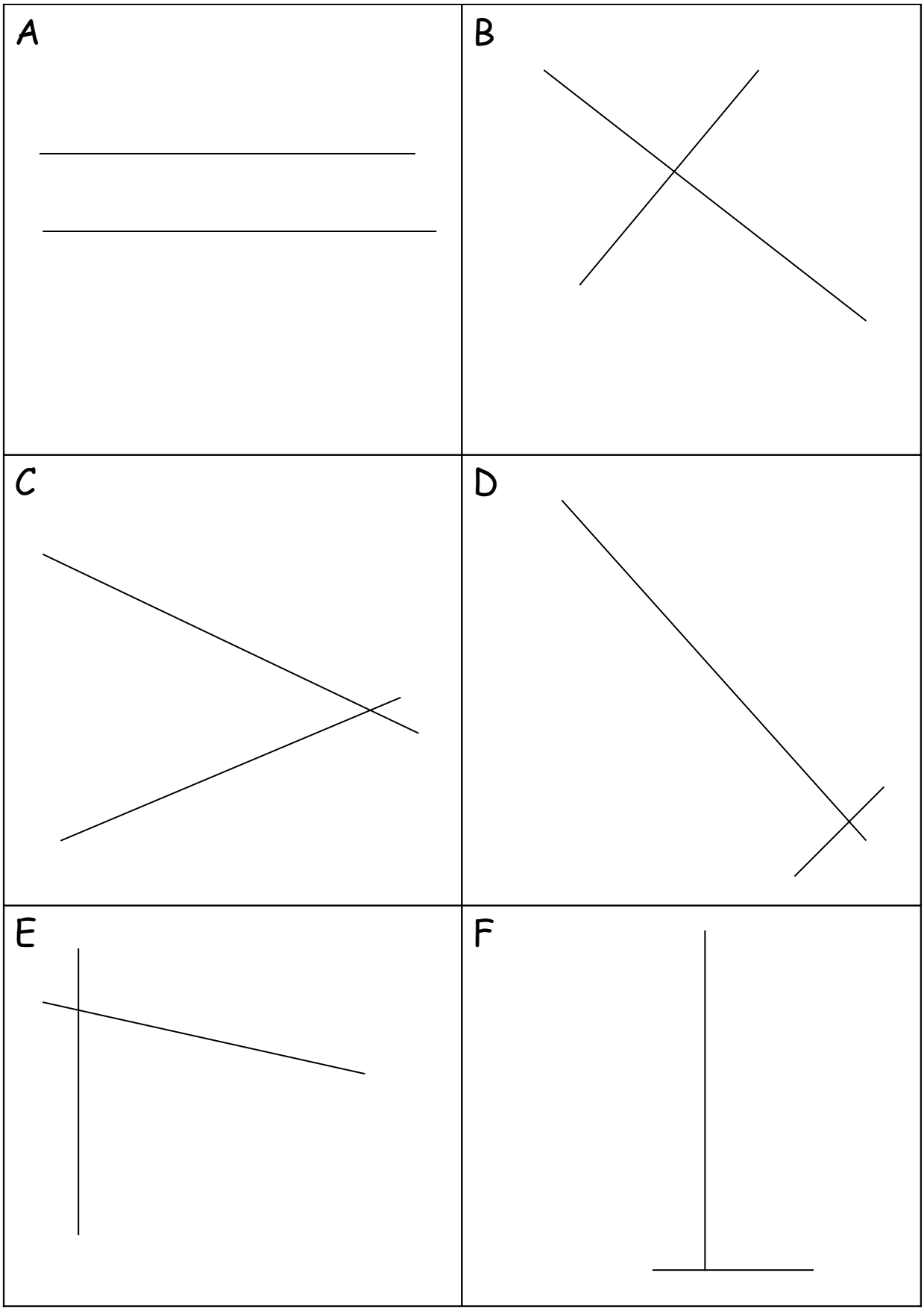

Entoure en couleur les droites perpendiculaires.

Deux droites sont perpendiculaires si elles se coupent en formant un angle droit.

Entoure en couleur les droites perpendiculaires.

A

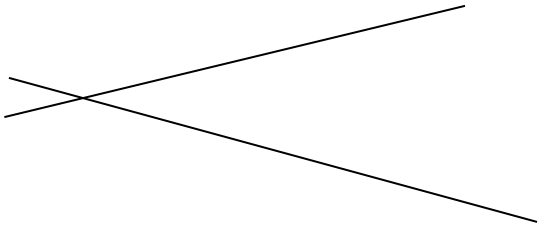

B

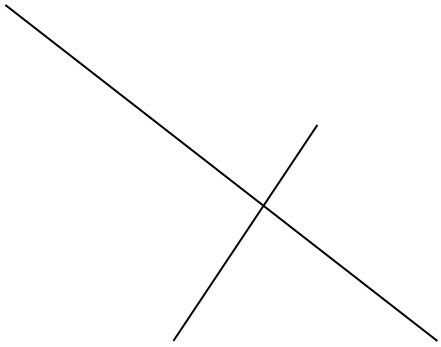

C

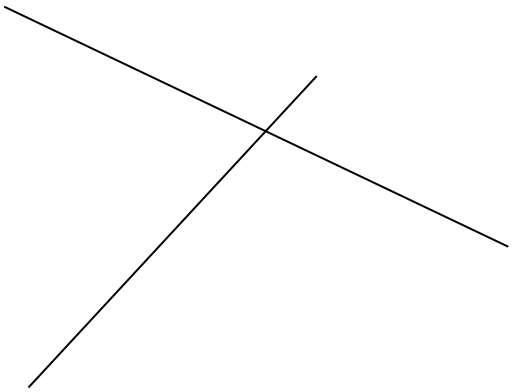

D

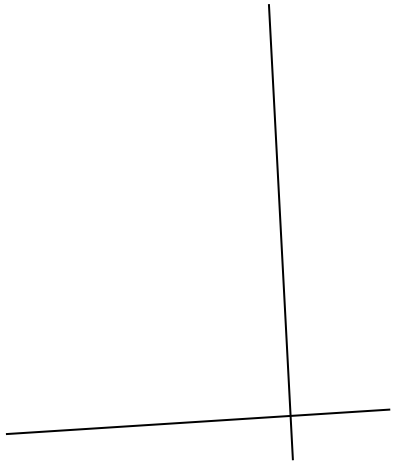

E

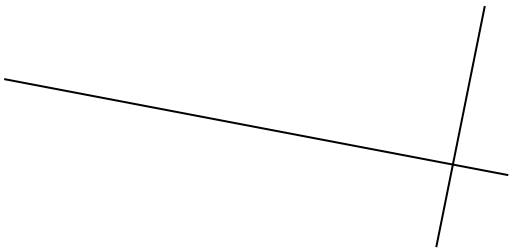

F

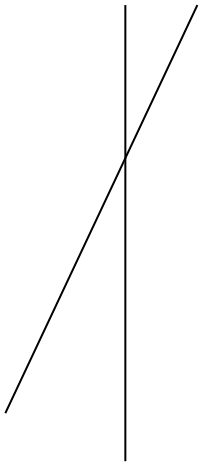

Deux droites sont perpendiculaires si elles se coupent en formant un angle droit.

Entoure en couleur les droites perpendiculaires.

A

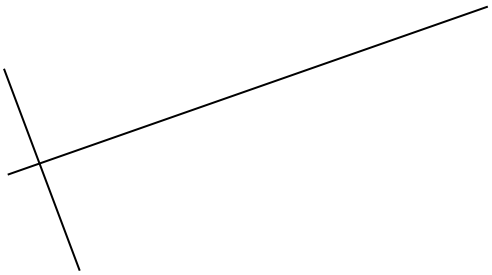

B

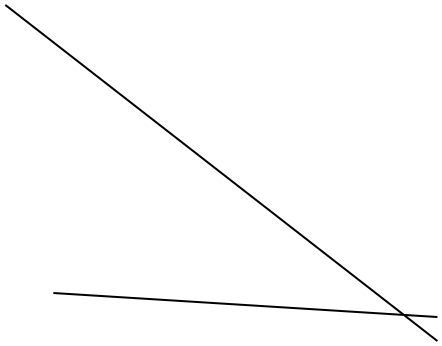

C

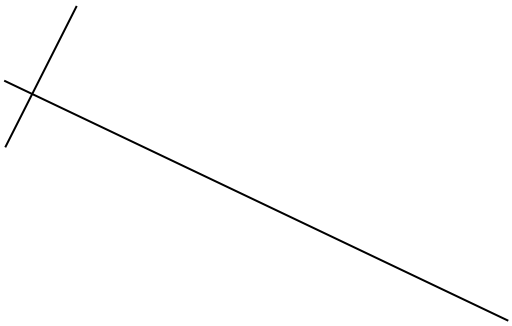

D

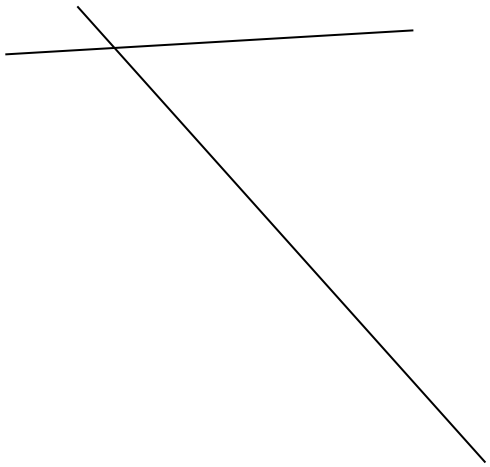

E

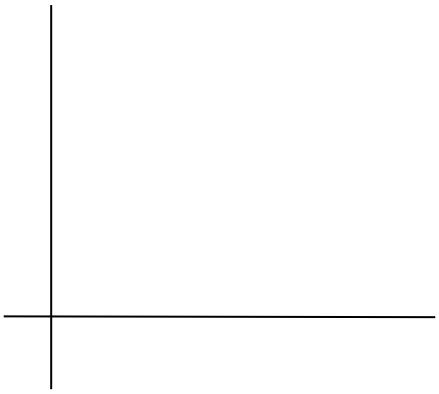

F

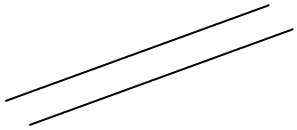

Deux droites sont perpendiculaires si elles se coupent en formant un angle droit.

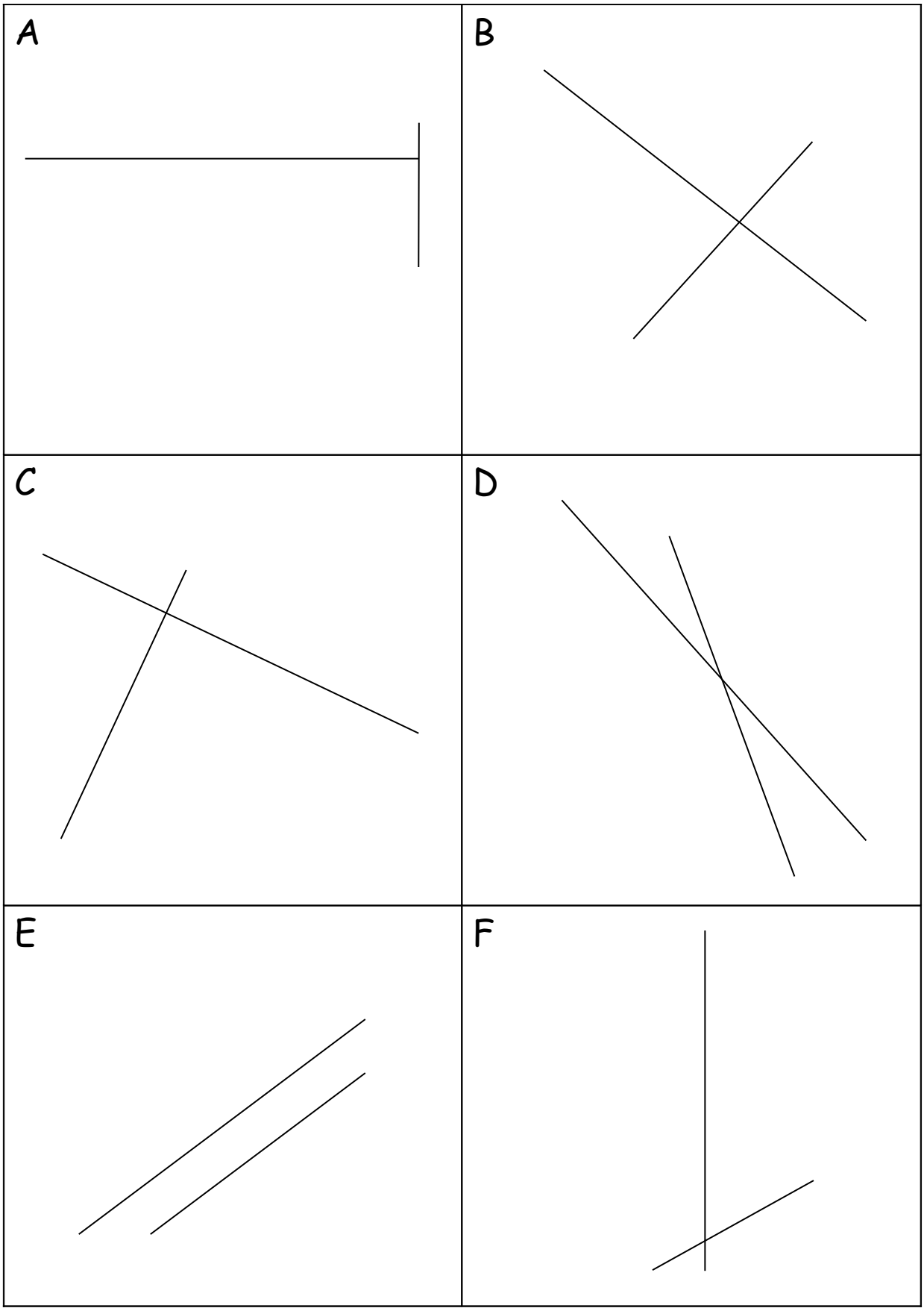

Entoure en couleur les droites perpendiculaires.

Deux droites sont perpendiculaires si elles se coupent en formant un angle droit.

Entoure en couleur les droites perpendiculaires.

A

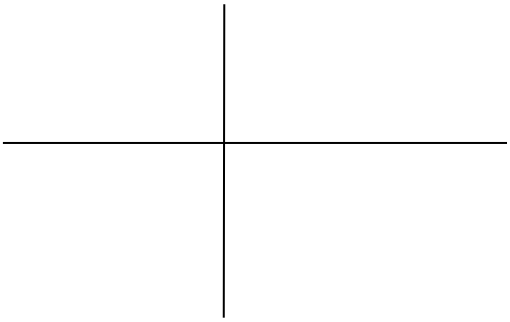

B

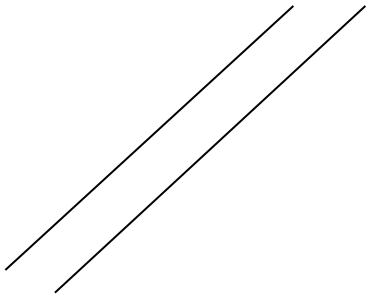

C

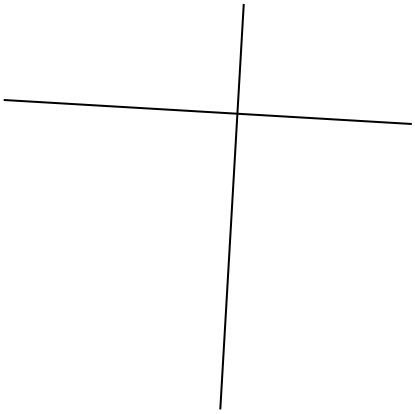

D

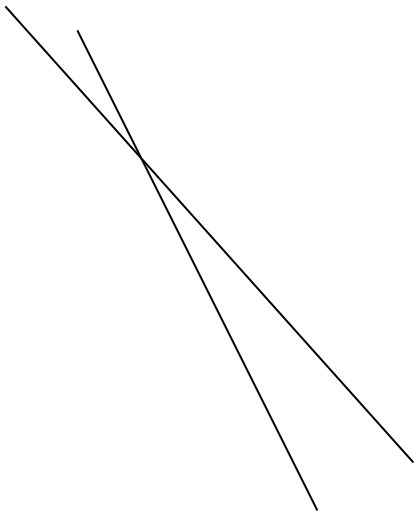

E

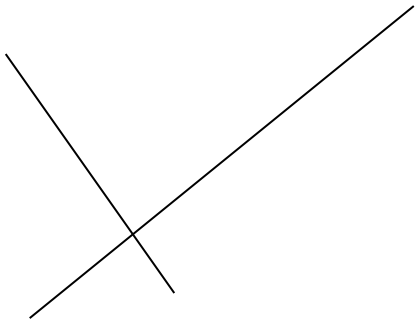

F

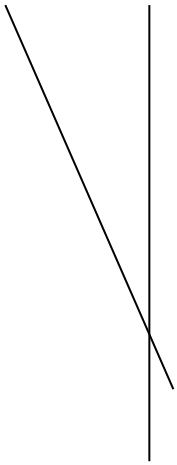

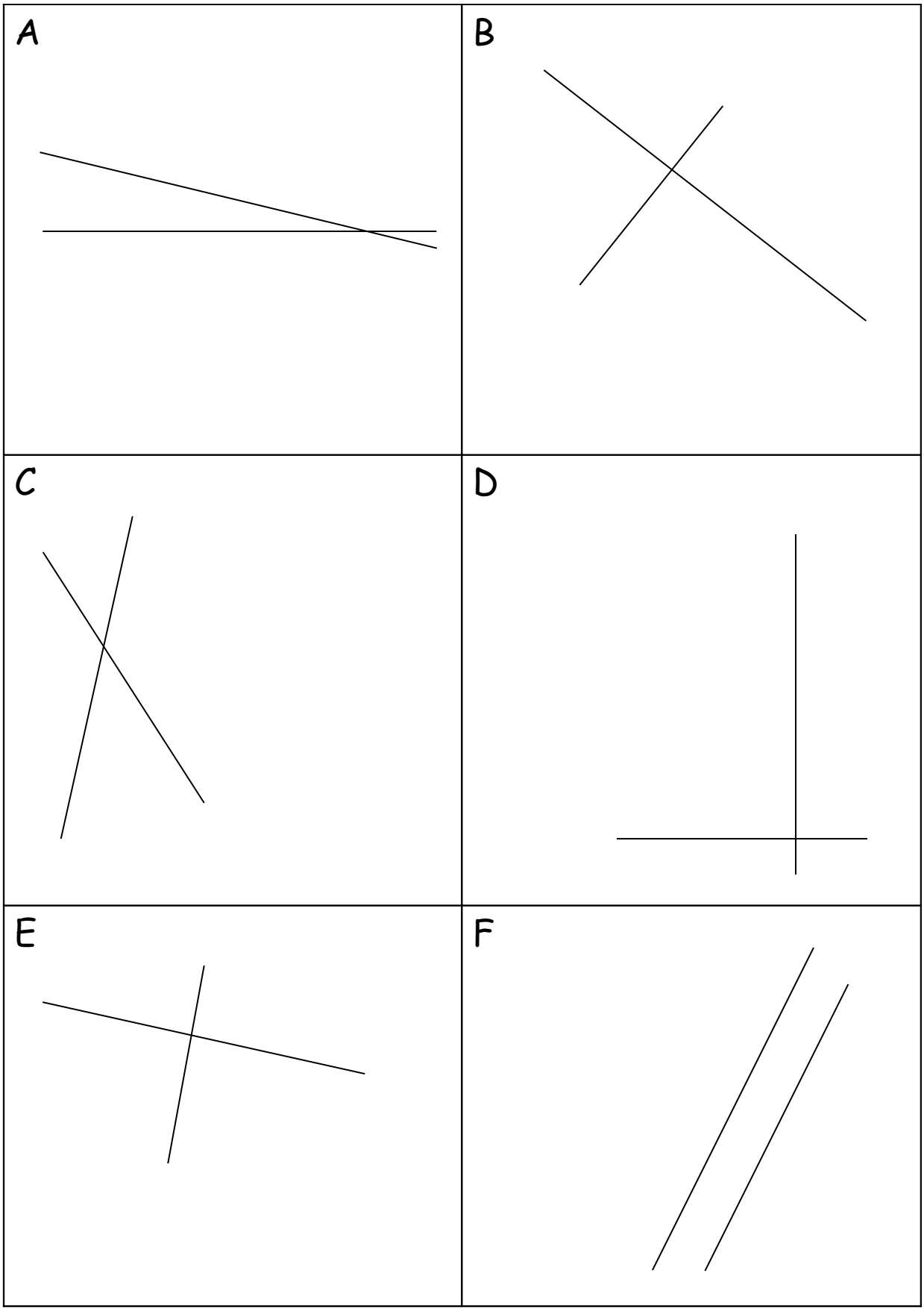

Deux droites sont perpendiculaires si elles se coupent en formant un angle droit.

Entoure en couleur les droites perpendiculaires.

Deux droites sont perpendiculaires si elles se coupent en formant un angle droit.

Entoure en couleur les droites perpendiculaires.

A

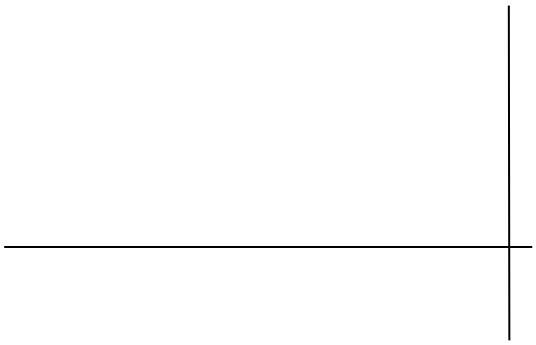

B

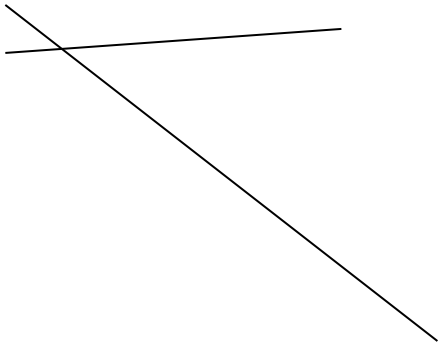

C

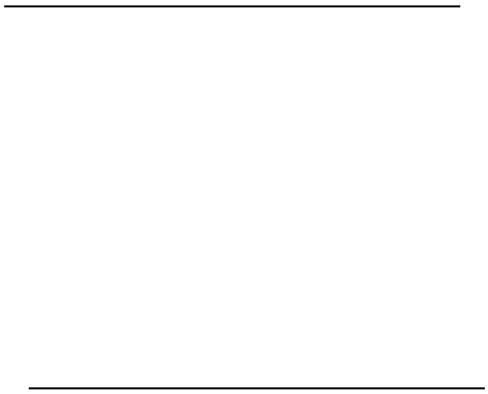

D

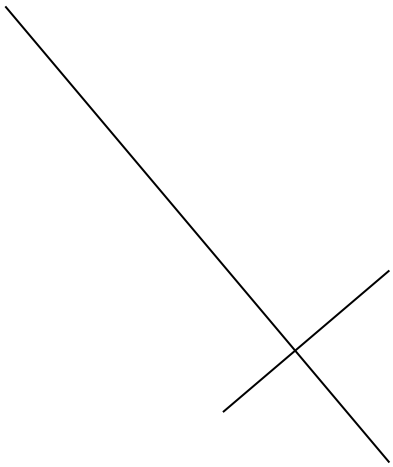

E

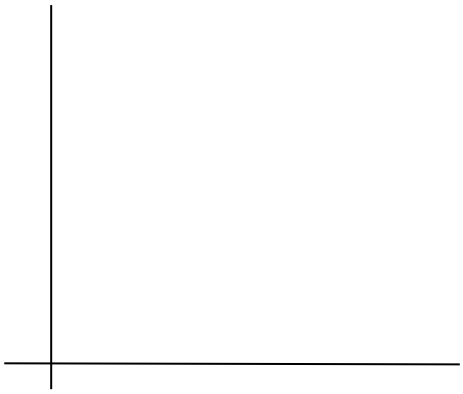

F

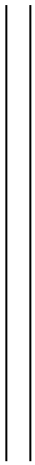

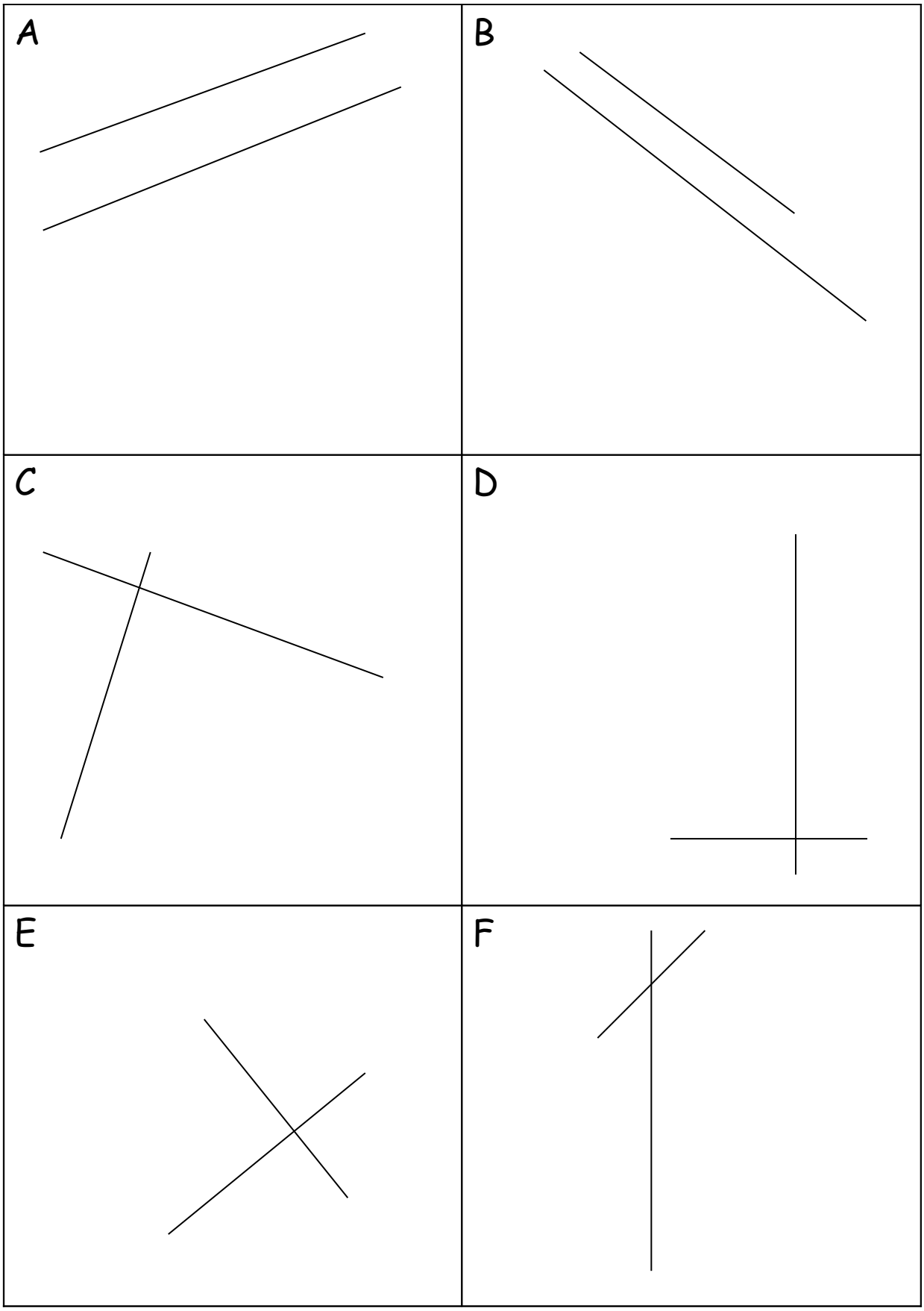

Deux droites sont perpendiculaires si elles se coupent en formant un angle droit.

Entoure en couleur les droites perpendiculaires.

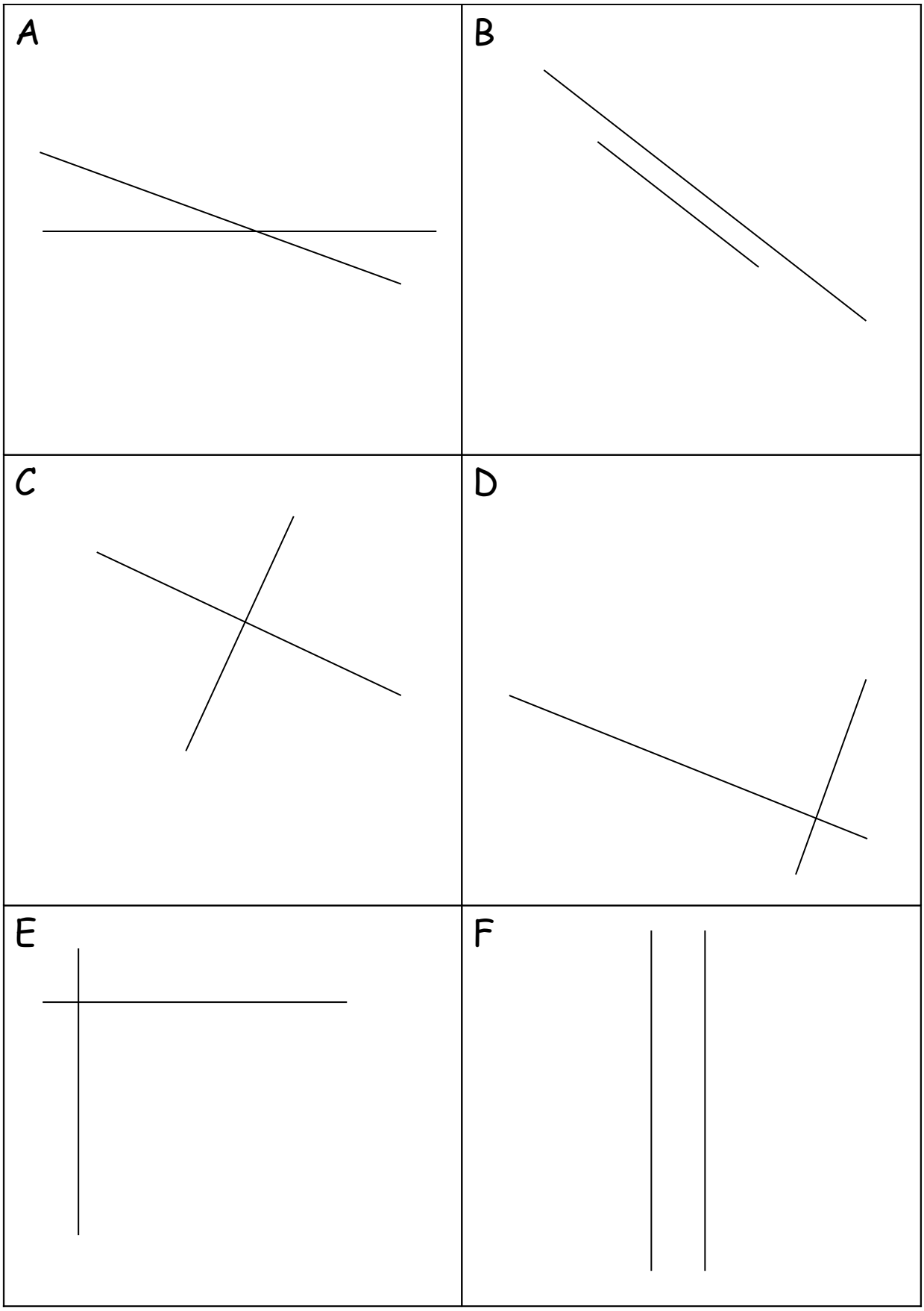

Deux droites sont perpendiculaires si elles se coupent en formant un angle droit.

Entoure en couleur les droites perpendiculaires.

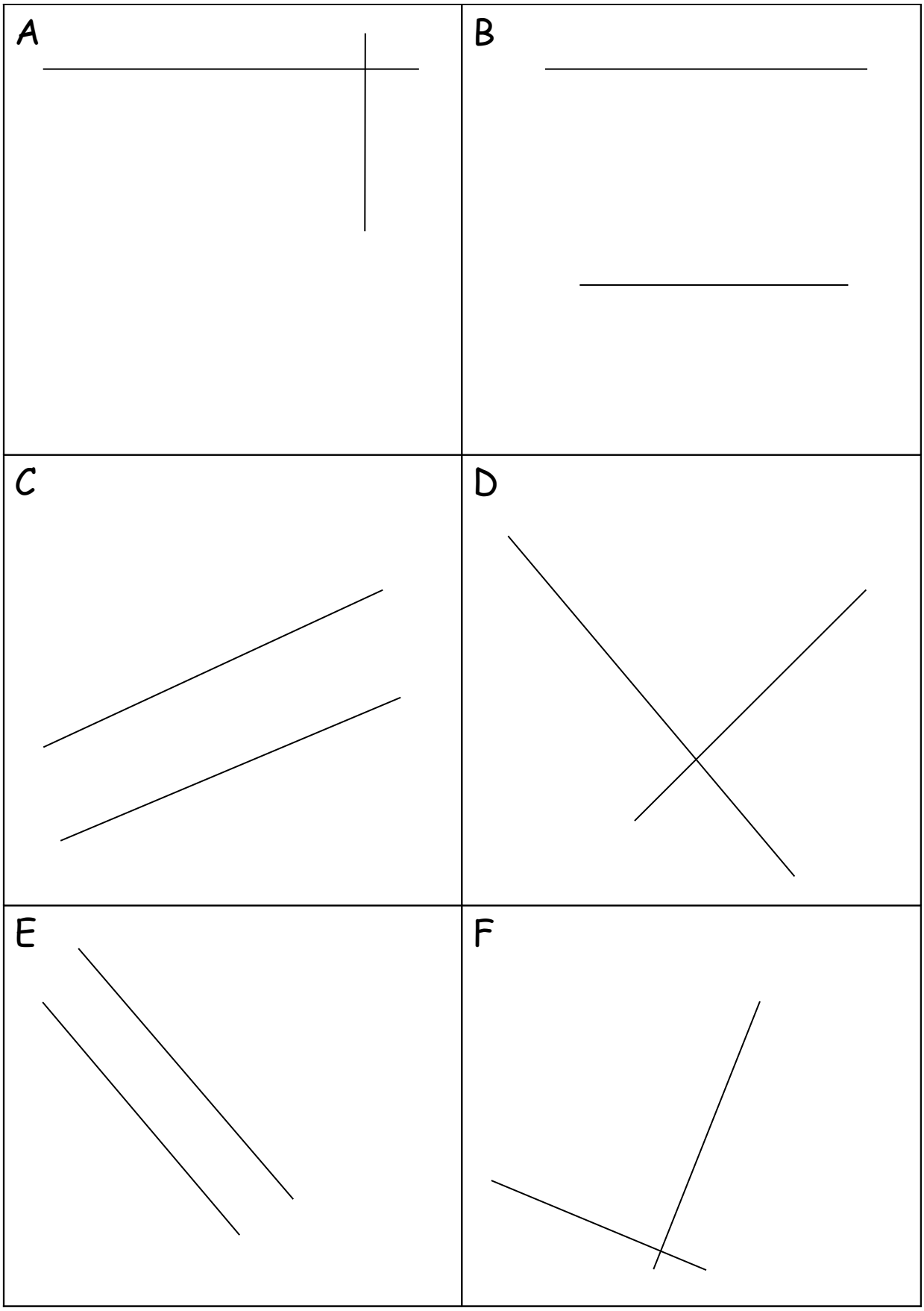

Deux droites sont perpendiculaires si elles se coupent en formant un angle droit.

Entoure en couleur les droites perpendiculaires.

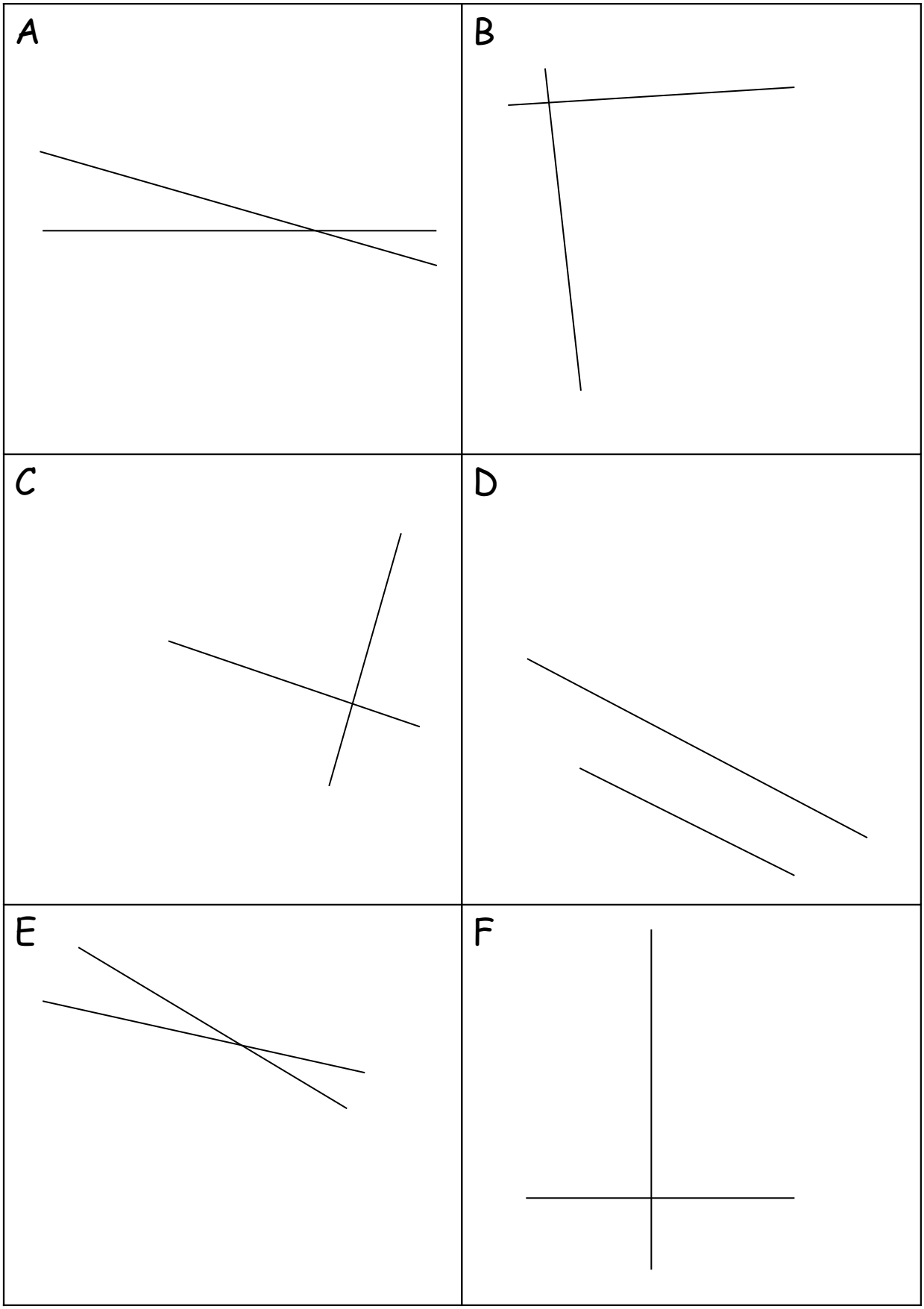

Deux droites sont perpendiculaires si elles se coupent en formant un angle droit.

Entoure en couleur les droites perpendiculaires.

Deux droites sont perpendiculaires si elles se coupent en formant un angle droit.

Entoure en couleur les droites perpendiculaires.

A

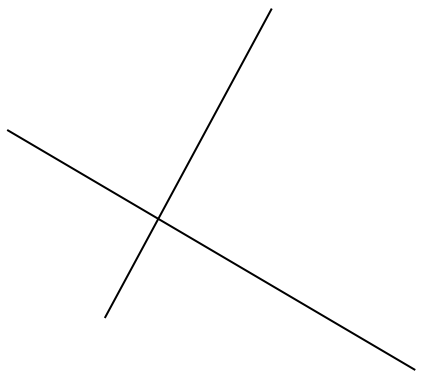

B

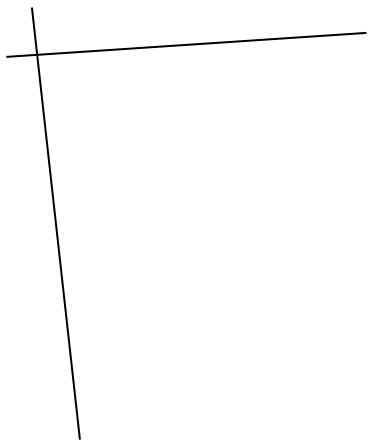

C

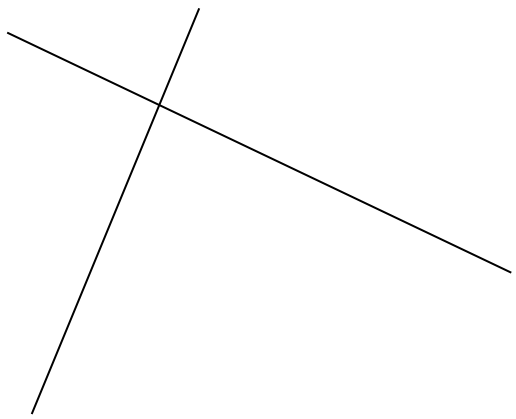

D

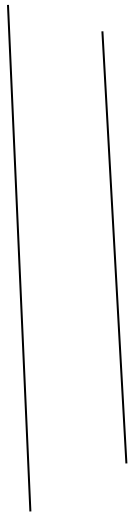

E

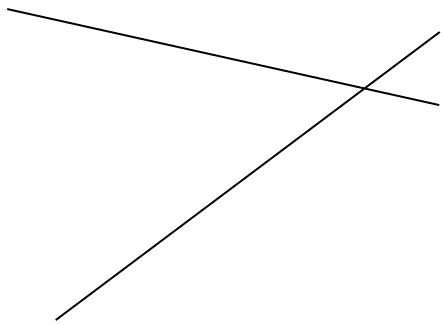

F

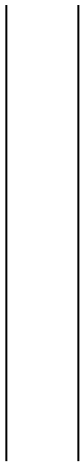