Je dois calculer 5 7 + 2 9 = ☐☐

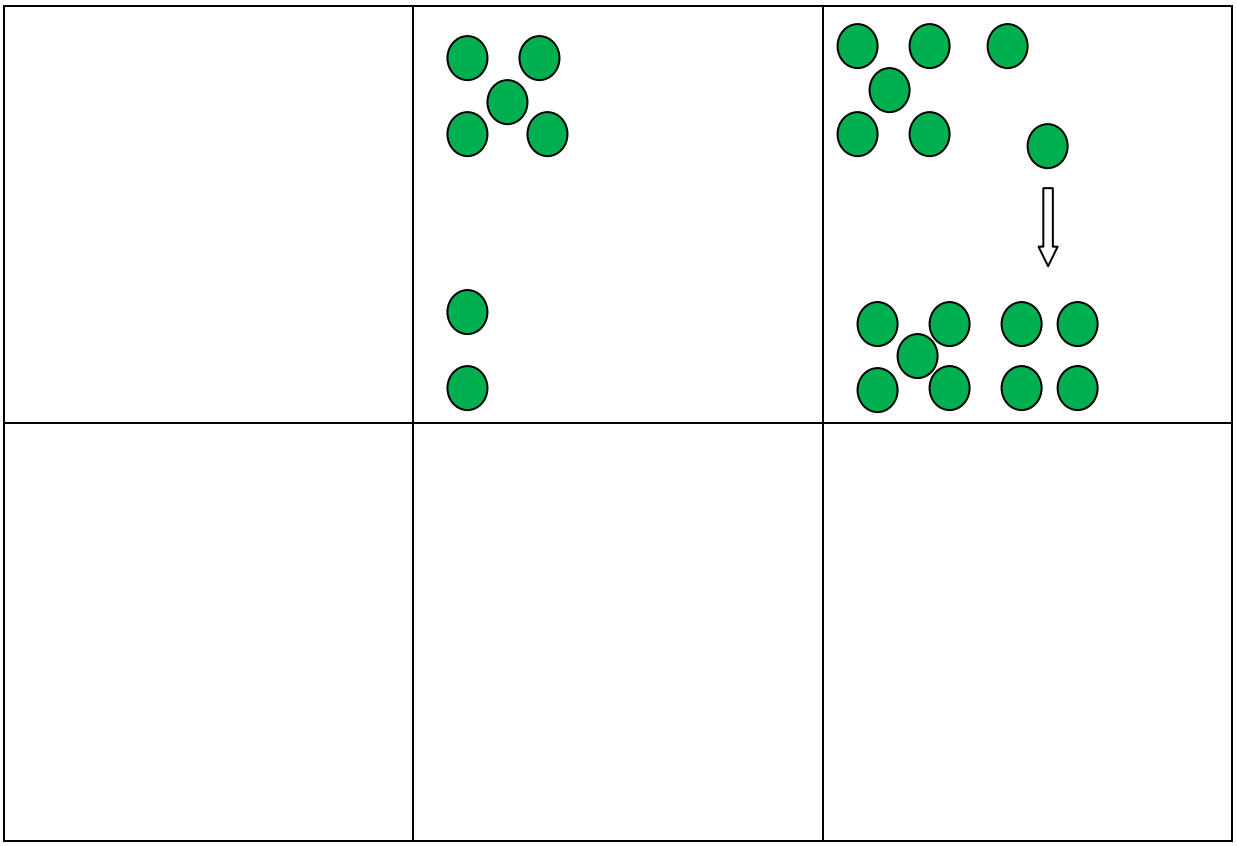

Je complète d'abord les 9 unités pour obtenir une dizaine.

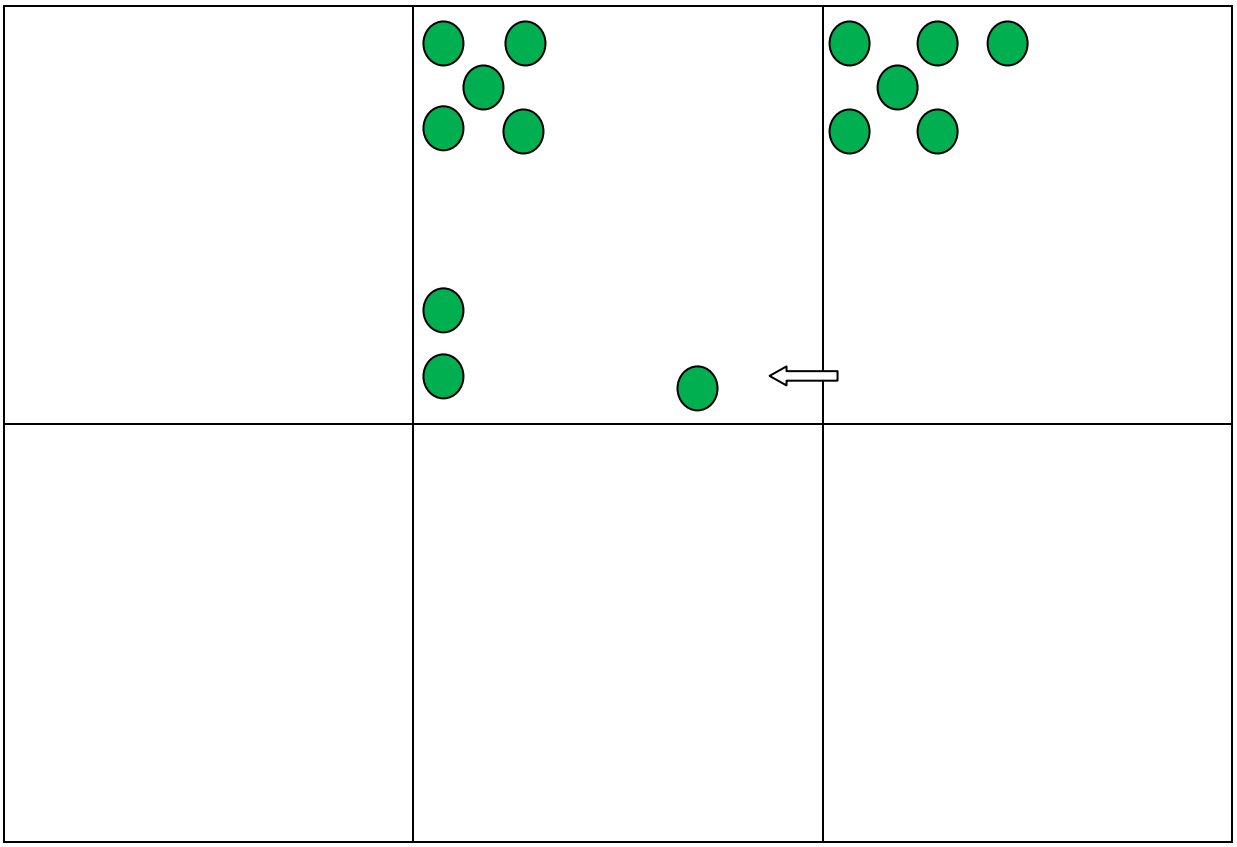

Je note le résultat.

5 7 + 2 9 = 8 6