100 centimes = 1 euros.

- Compte combien tu as de centimes
- Puis, compte combien ça fait d'euros.

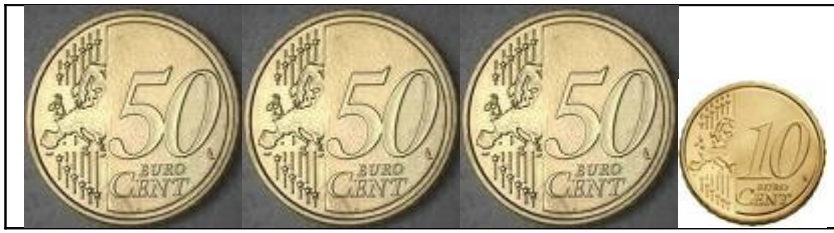

= ……centimes = …… € ……centimes

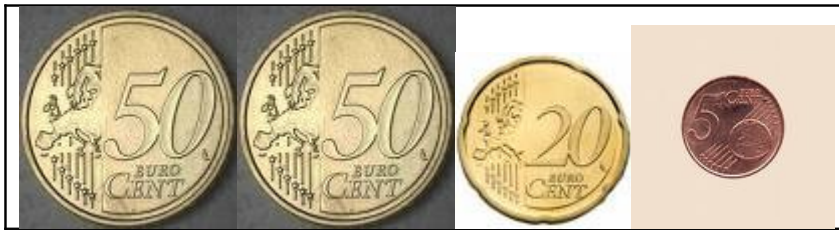

= ……centimes = …… € ……centimes

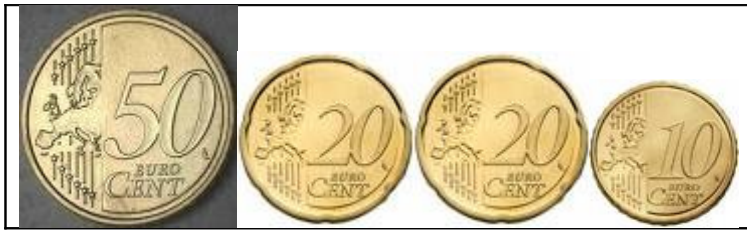

= ……centimes = …… € ……centimes

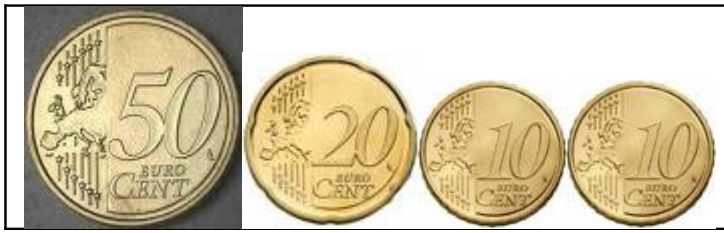

= ……centimes = …… € ……centimes

100 centimes = 1 euros.

- Compte combien tu as de centimes
- Puis, compte combien ça fait d'euros.

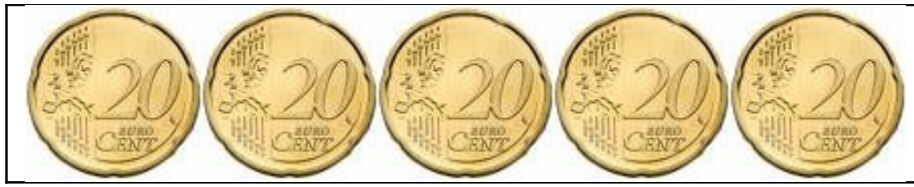

= ……centimes = …… € ……centimes

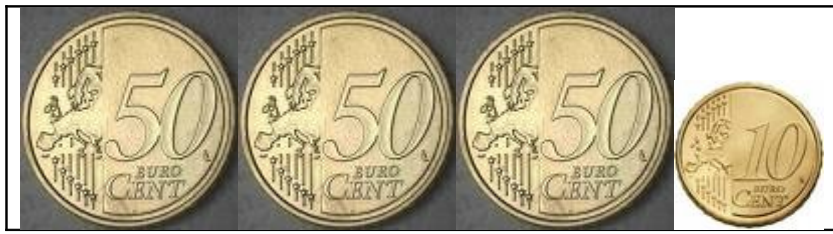

= ……centimes = …… € ……centimes

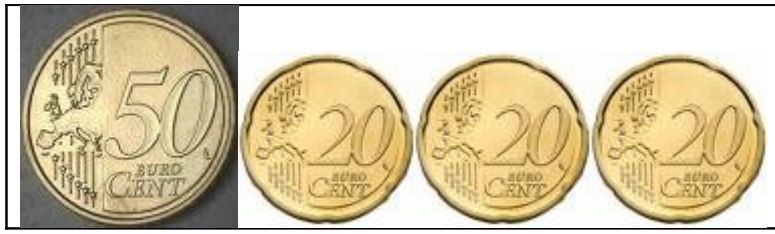

= ……centimes = …… € ……centimes

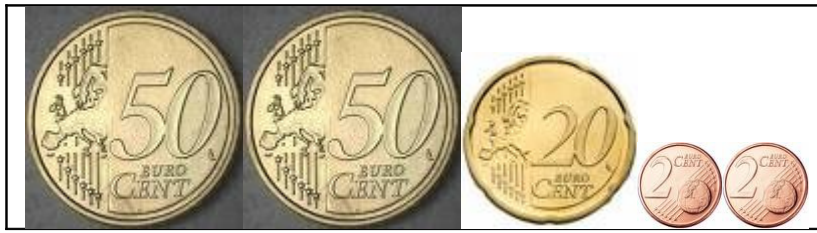

= ……centimes = …… € ……centimes

100 centimes = 1 euros.

- Compte combien tu as de centimes
- Puis, compte combien ça fait d'euros.

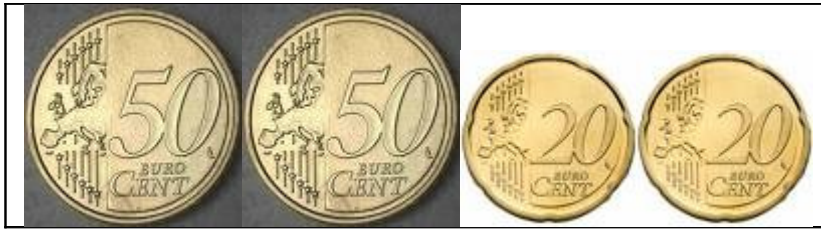

= ……centimes = …… € ……centimes

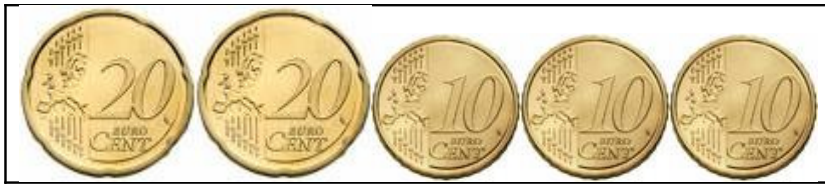

= ……centimes = …… € ……centimes

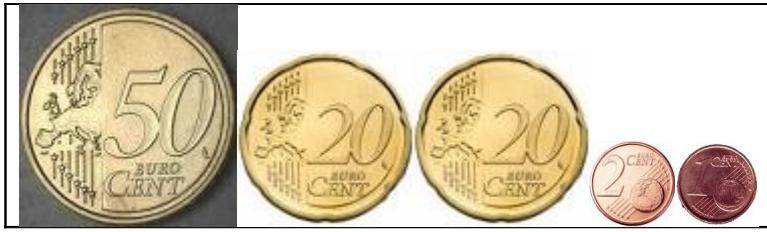

= ……centimes = …… € ……centimes

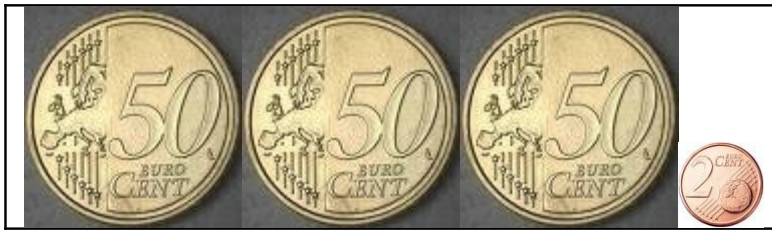

= ……centimes = …… € ……centimes

100 centimes = 1 euros.

- Compte combien tu as de centimes
- Puis, compte combien ça fait d'euros.

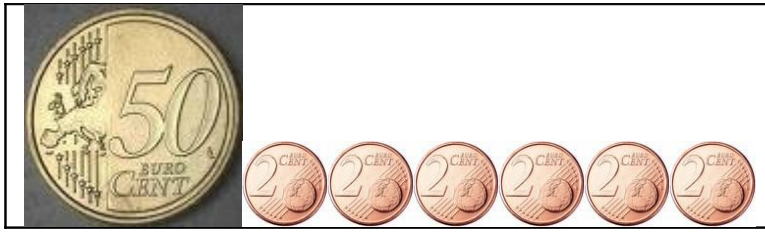

= ……centimes = …… € ……centimes

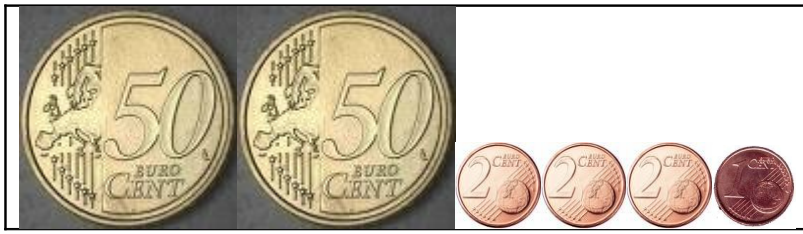

= ……centimes = …… € ……centimes

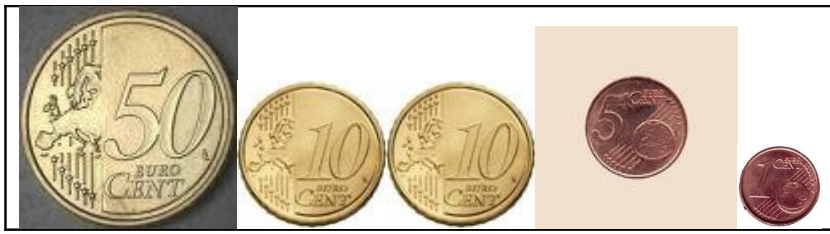

= ……centimes = …… € ……centimes

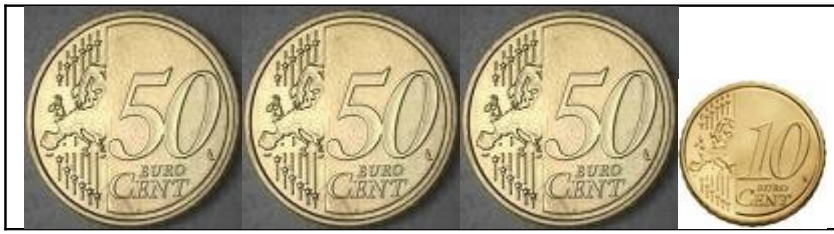

= ……centimes = …… € ……centimes

100 centimes = 1 euros.

- Compte combien tu as de centimes
- Puis, compte combien ça fait d'euros.

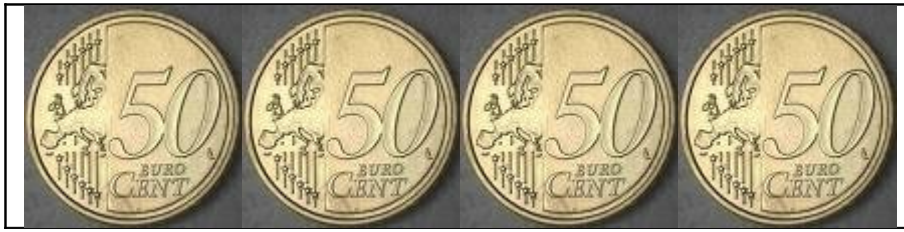

= ……centimes = …… € ……centimes

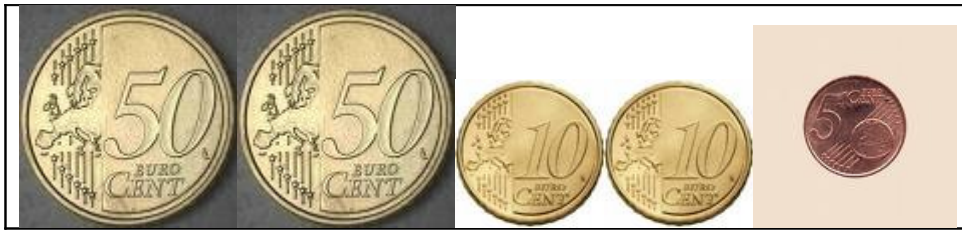

= ……centimes = …… € ……centimes

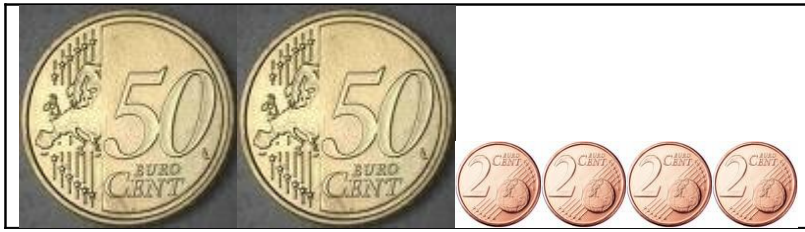

= ……centimes = …… € ……centimes

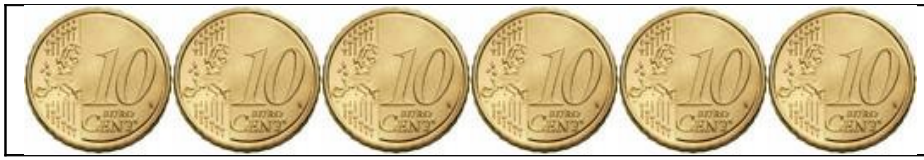

= ……centimes = …… € ……centimes

100 centimes = 1 euros.

- Compte combien tu as de centimes
- Puis, compte combien ça fait d'euros.

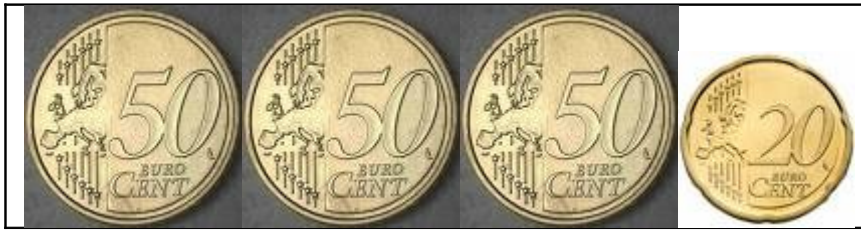

= ……centimes = …… € ……centimes

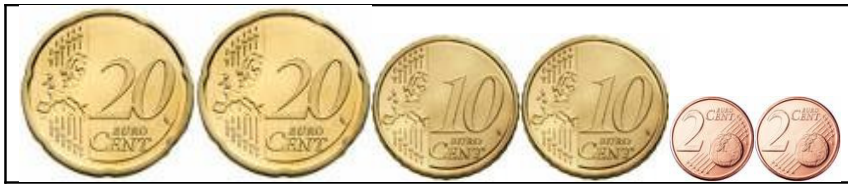

= ……centimes = …… € ……centimes

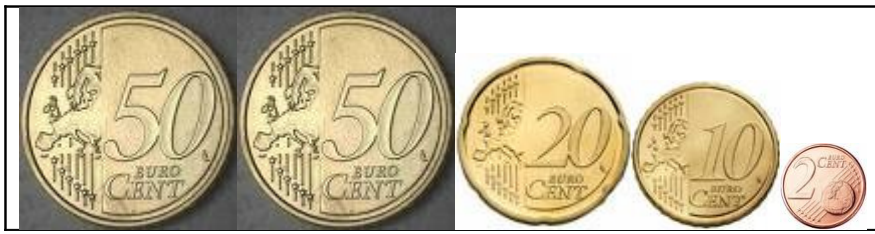

= ……centimes = …… € ……centimes

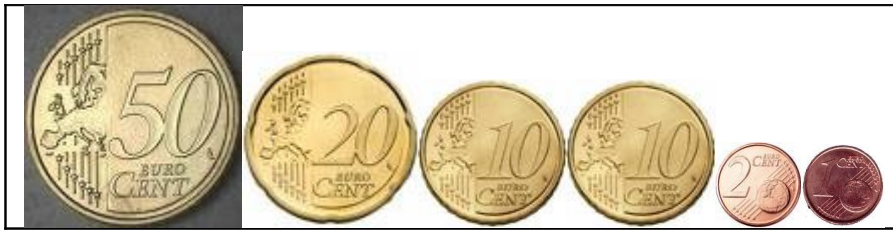

= ……centimes = …… € ……centimes

100 centimes = 1 euros.

- Compte combien tu as de centimes
- Puis, compte combien ça fait d'euros.

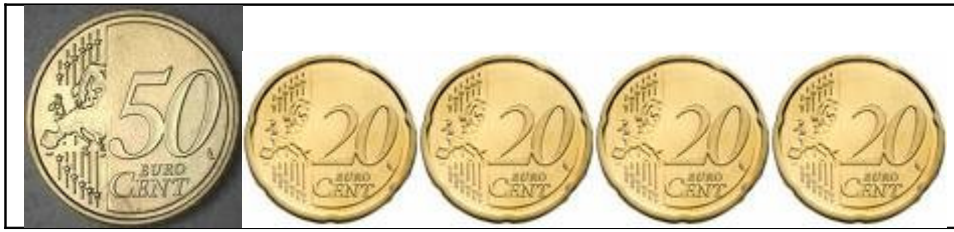

= ……centimes = …… € ……centimes

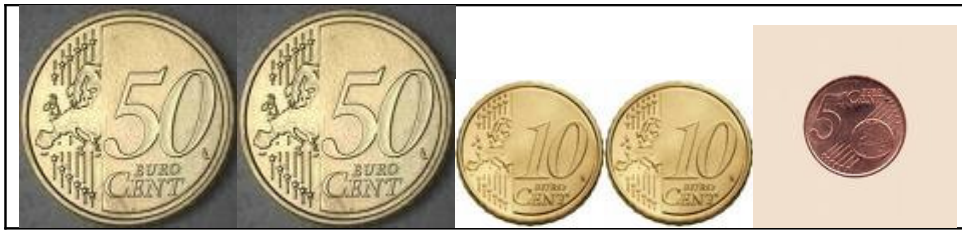

= ……centimes = …… € ……centimes

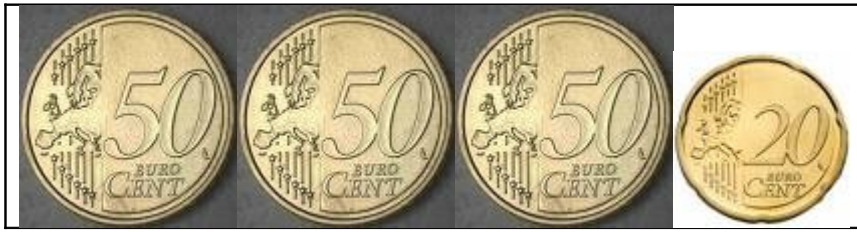

= ……centimes = …… € ……centimes

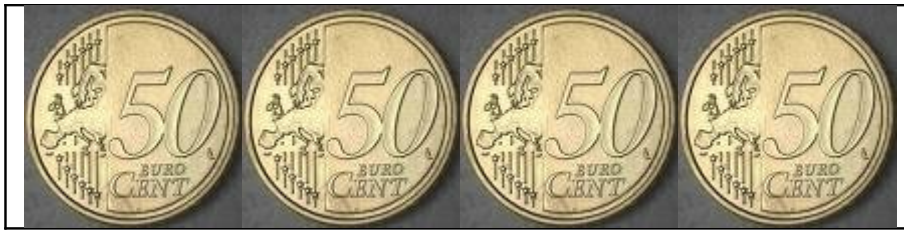

= ……centimes = …… € ……centimes

100 centimes = 1 euros.

- Compte combien tu as de centimes
- Puis, compte combien ça fait d'euros.

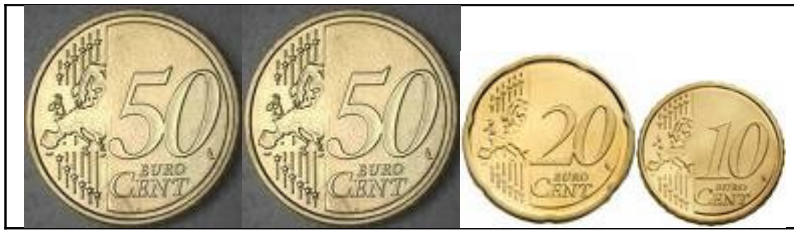

= ……centimes = …… € ……centimes

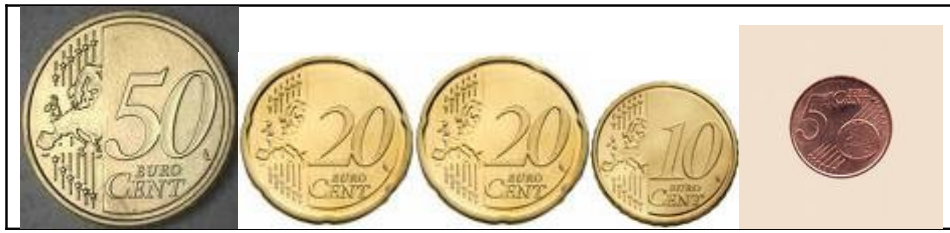

= ……centimes = …… € ……centimes

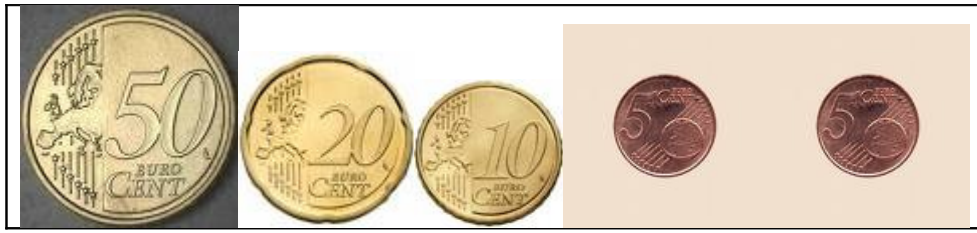

= ……centimes = …… € ……centimes

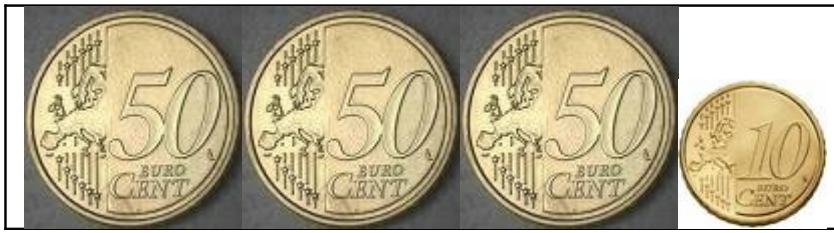

= ……centimes = …… € ……centimes

100 centimes = 1 euros.

- Compte combien tu as de centimes
- Puis, compte combien ça fait d'euros.

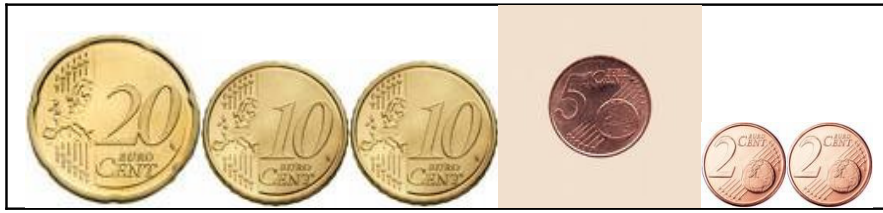

= ……..centimes = …… € ……centimes

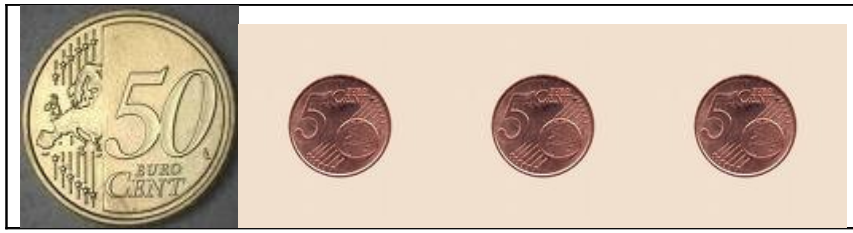

= ……centimes = …… € ……centimes

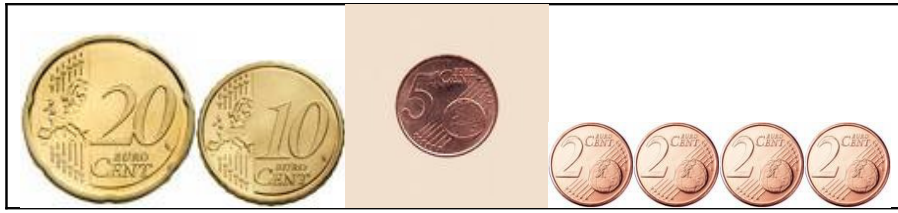

= ……centimes = …… € ……centimes

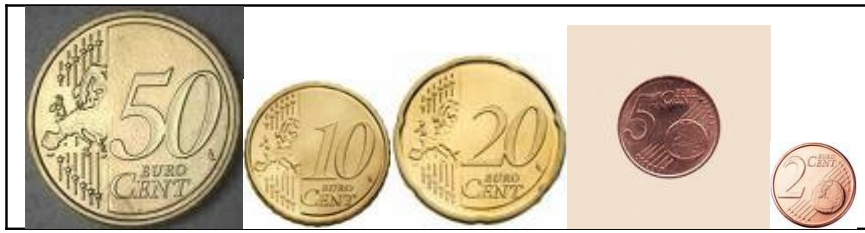

= ……centimes = …… € ……centimes

100 centimes = 1 euros.

- Compte combien tu as de centimes
- Puis, compte combien ça fait d'euros.

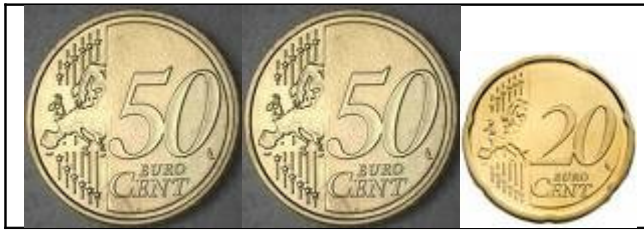

= ……centimes = …… € ……centimes

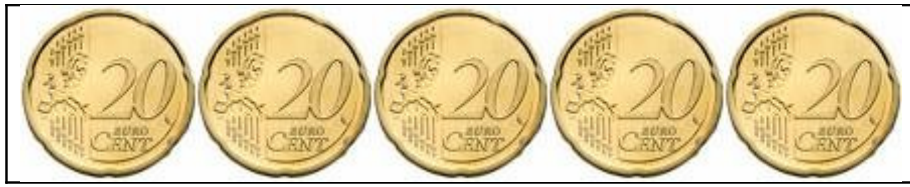

= ……centimes = …… € ……centimes

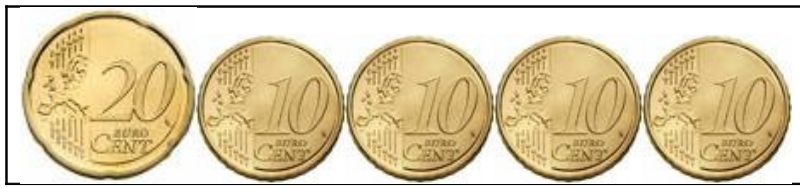

= ……centimes = …… € ……centimes

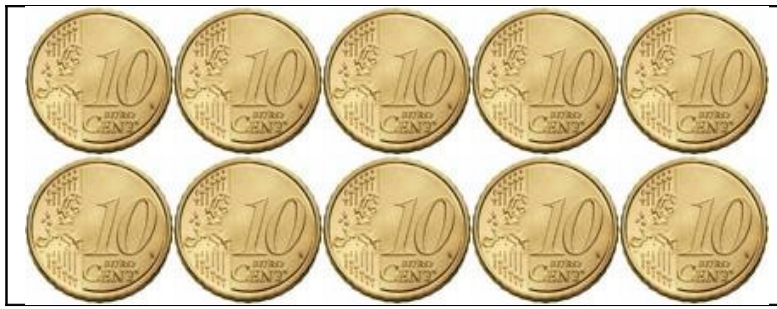

= ……centimes = …… € ……centimes

100 centimes = 1 euros.

- Compte combien tu as de centimes
- Puis, compte combien ça fait d'euros.

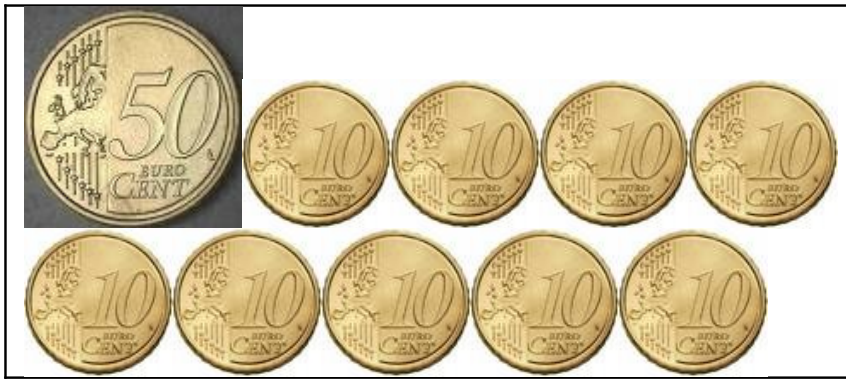

= ……centimes = …… € ……centimes

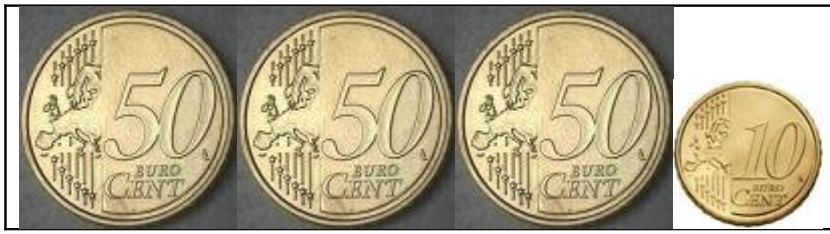

= ……centimes = …… € ……centimes

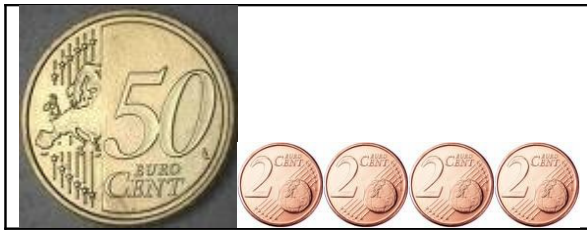

= ……centimes = …… € ……centimes

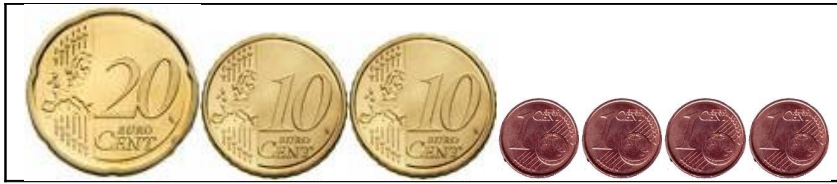

= ……centimes = …… € ……centimes

100 centimes = 1 euros.

- Compte combien tu as de centimes
- Puis, compte combien ça fait d'euros.

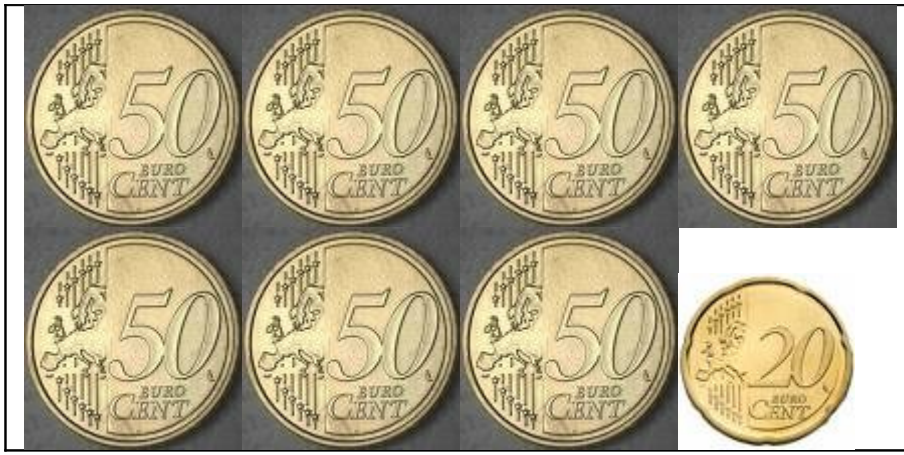

= ……centimes = …… € ……centimes

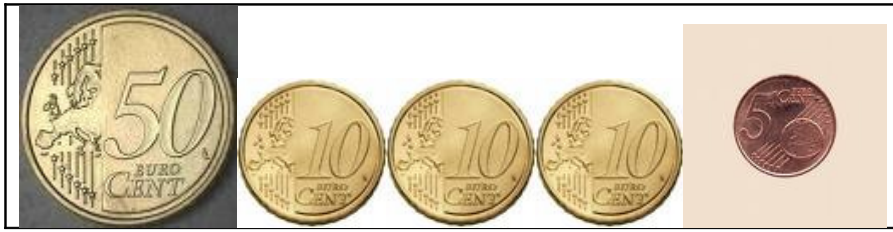

= ……centimes = …… € ……centimes

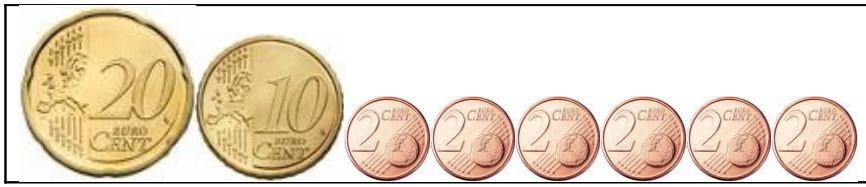

= ……centimes = …… € ……centimes

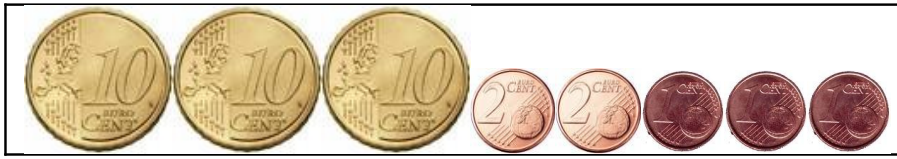

= ……centimes = …… € ……centimes